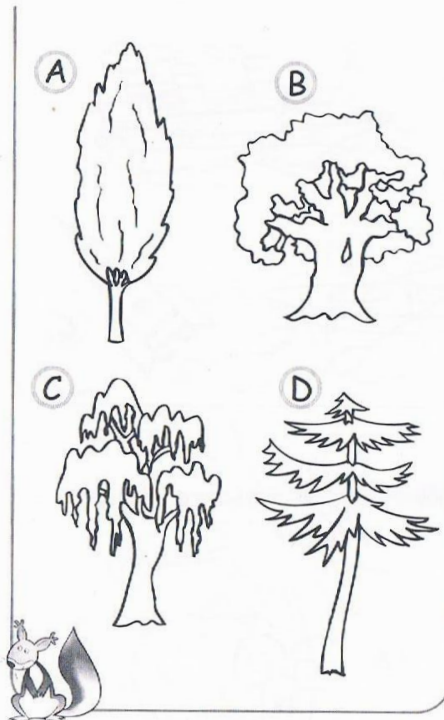


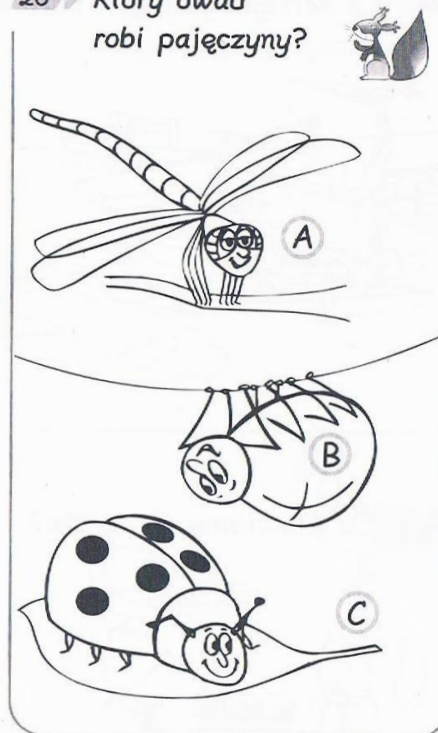
Środa, 6.05

Odpowiedz na pytania w zeszycie.


19 → Które drzewo ma igły?



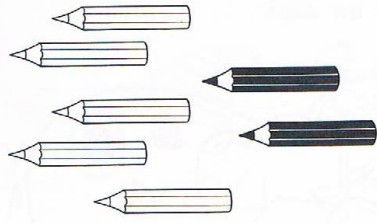
20 → Który owad robi pajęczyny?




21 → Które zwierzę nazywa się tak samo jak sprzęt ogrodniczy?




Spróbuj ułożyć działania.



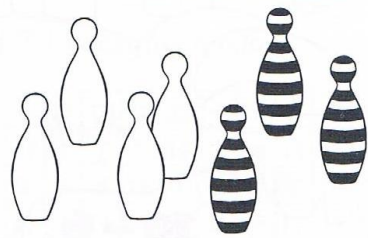
$$5 + 2 = 7$$



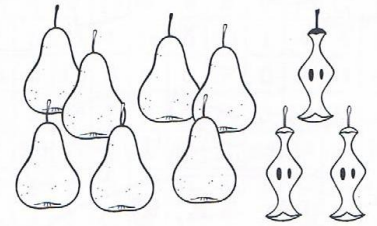
$$5 - 2 = 3$$




.....



.....



.....



.....